Name: _____ Date:_____

Section # _____

Microscope assignment

10 pts

Slide: Crossed Threads

Magnification: _____

Which thread is on top? _____

Slide: Amoeba

Magnification: _____

Label the following: Nucleus, pseudopodia

Slide: Cheek cells

Magnification: _____

Slide: Elodea

Magnification: _____

Name: _____ Date:_____
Section # _____

Slide: Muscle Types: Striated
Magnification: _____
Label: muscle bundle, nucleus

Slide: Muscle Types: Smooth
Magnification: _____
Label: nucleus

Slide: Muscle Types: Cardiac
Magnification: _____
Label: nucleus, intercalated disk

Slide: Neurons
Magnification: _____
Label: axon, nucleus

Name: _____ Date:_____

Section # _____

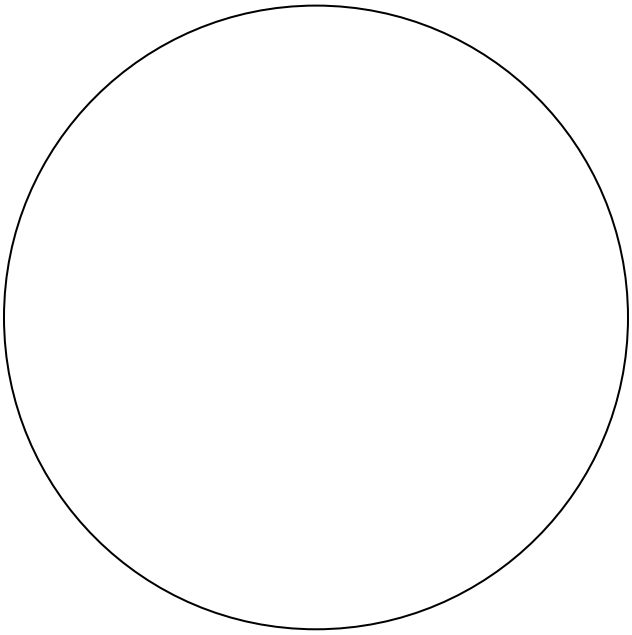

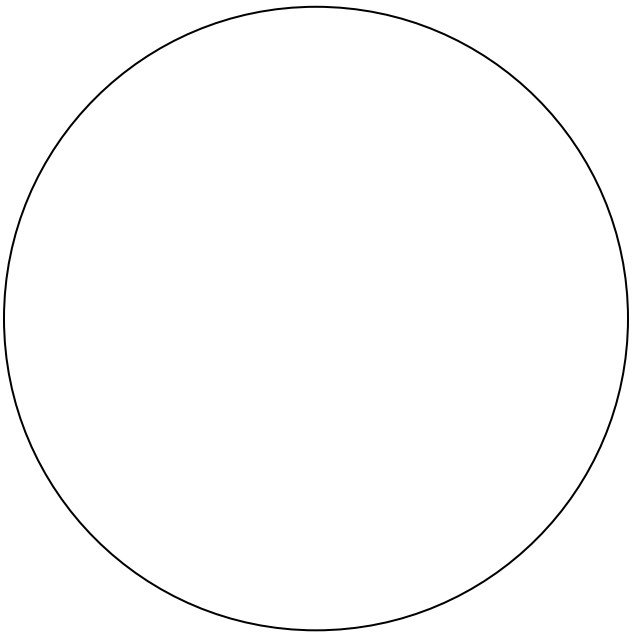

Slide: Bone
Magnification: _____
Label: Central canal, lacunae

Slide: Pond water
Magnification: _____